Name: _____ Date: _____

Cocoa Factors

Directions

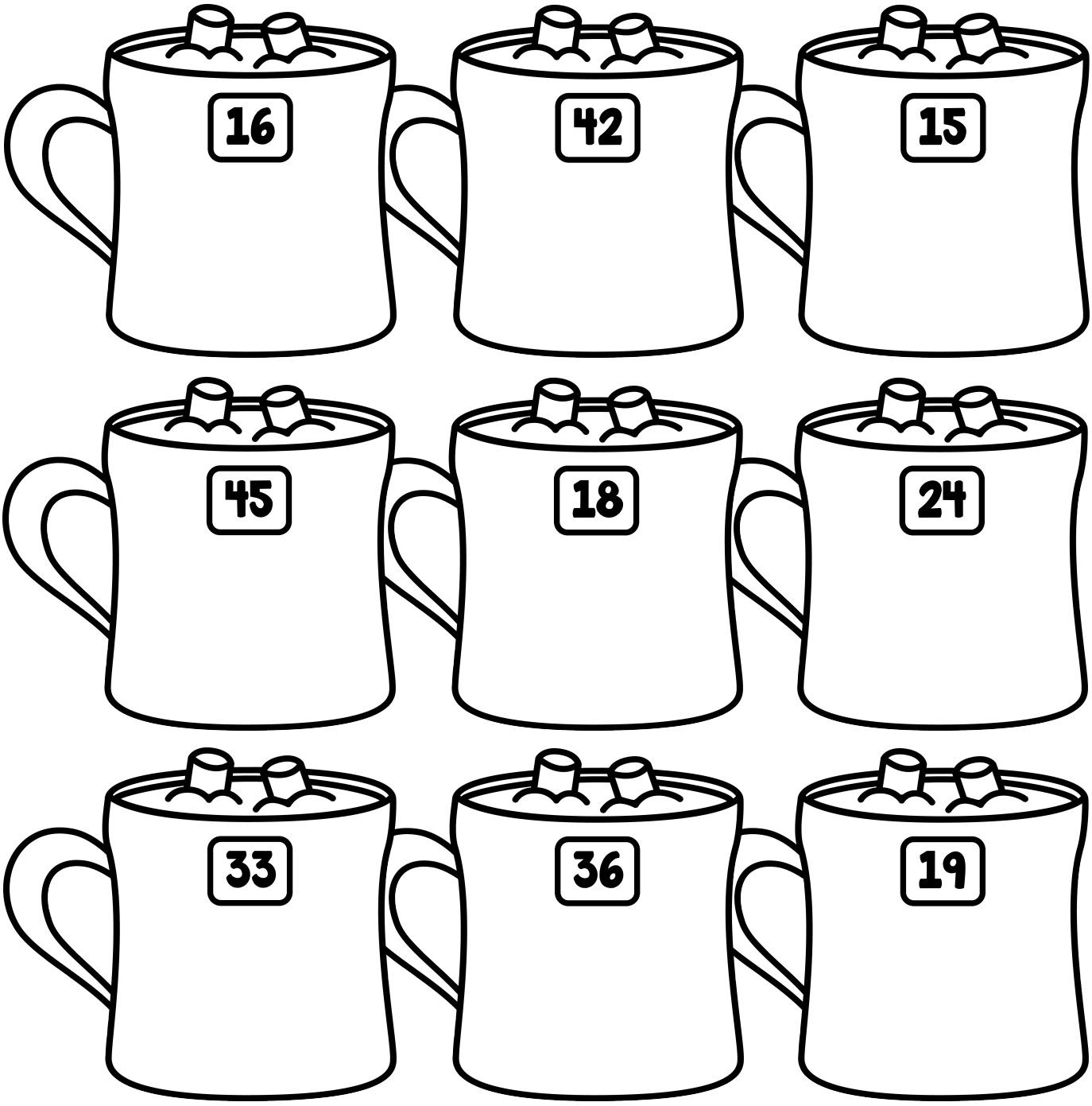

Write the factor pairs for the number in each mug. Then color the mug with the most factor pairs red and color the mug with the least amount of factor pairs green.

4.OA.4 Find all factor pairs for a whole number in the range of 1-100.

Rainy Day MULTIPLES

Name: _____ Date: _____

Directions: Write the first five multiples for each number on the rain boot.

1.

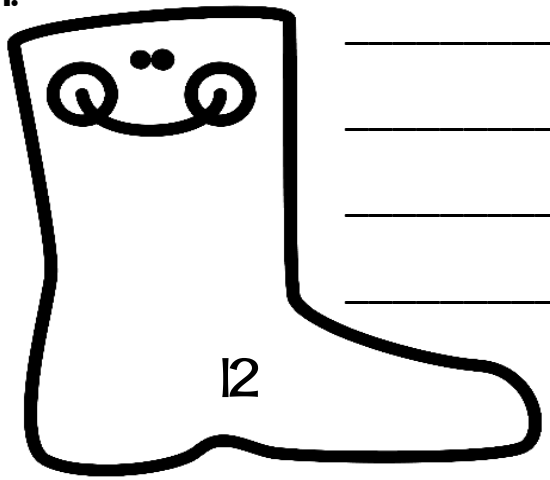

_____

_____

_____

_____

2.

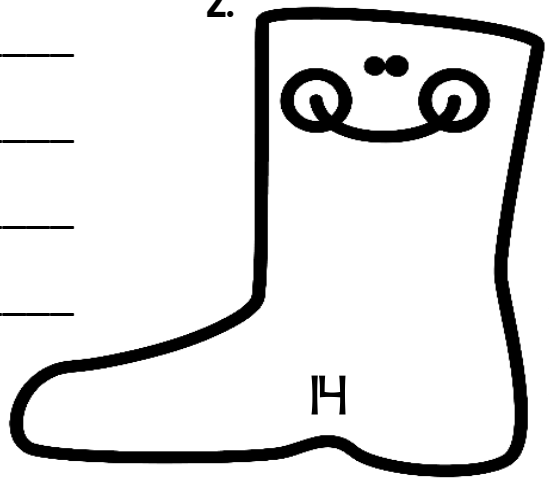

_____

_____

_____

_____

_____

_____

3.

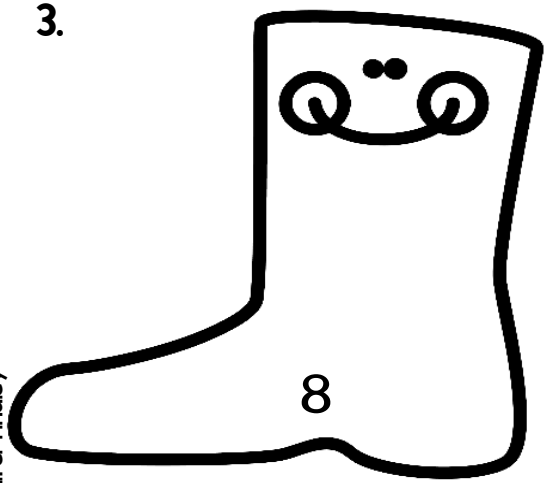

_____

_____

_____

_____

_____

_____

4.

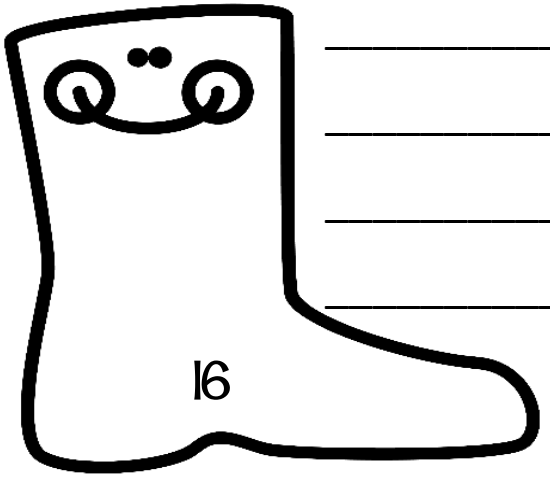

_____

_____

_____

_____

©Jennifer Findley