Working with Fraction Peeps

Name: _____ Date: _____

Directions: Solve each fraction equation. Show your work inside the peep (and the back, if needed).

1. $\frac{3}{6} + \frac{1}{6} =$

_____

2. $\frac{7}{8} - \frac{2}{8} =$

_____

3. $2\frac{1}{8} - \frac{6}{8} =$

_____

4. $3\frac{1}{3} + 1\frac{1}{3} =$

_____

5. $2\frac{2}{6} + 1\frac{4}{6} =$

_____

6. $3\frac{3}{4} - 1\frac{3}{4} =$

_____

©Jennifer Findley

Hot Air Balloon Numbers

Name: _____ Date: _____

Directions: Follow the directions to write the number in a different form.

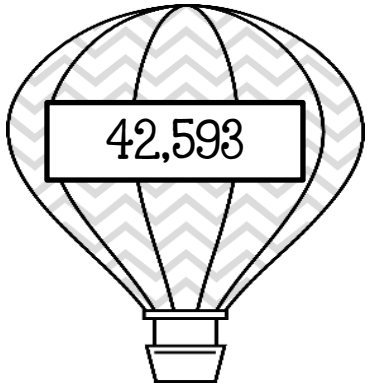

1.

Expanded Form

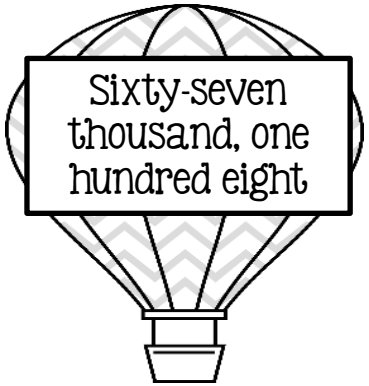

2.

Base Ten Numeral Form

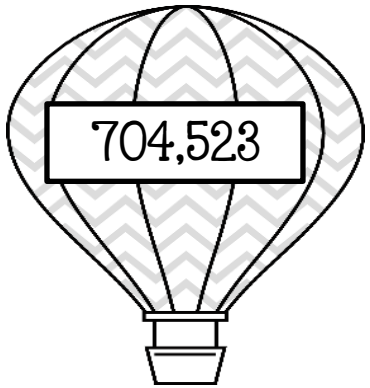

3.

Number Name Form

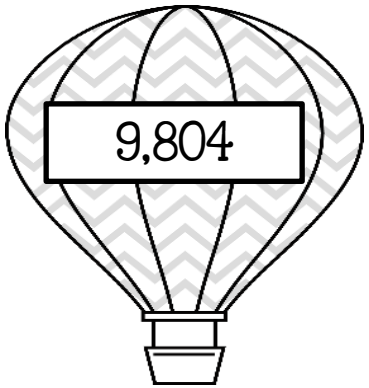

4.

Number Name Form

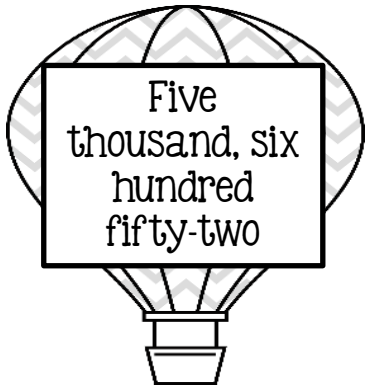

5.

Expanded Form

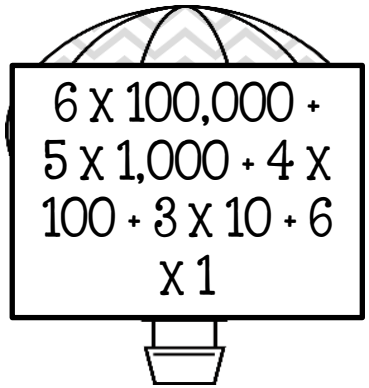

6.

Base Ten Numeral Form

©Jennifer Findley